Geometry

10.7 Circles in the Coordinate Plane

Standard equation of a circle

_____

(h, k) is the _____ of the circle and r is the _____

Write the equation of the circle in the graph.

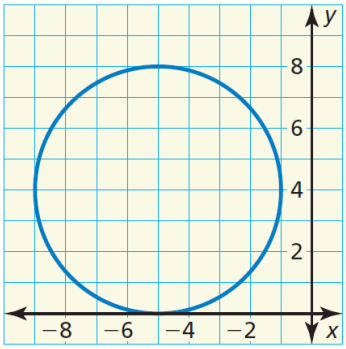

Write the standard equation of the circle.

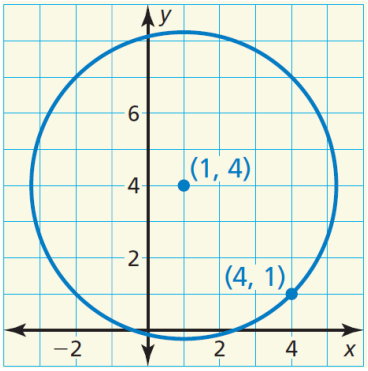

Graph Circles

Plot the _____

Move every _____ the distance _____ from the center.

Draw a _____.

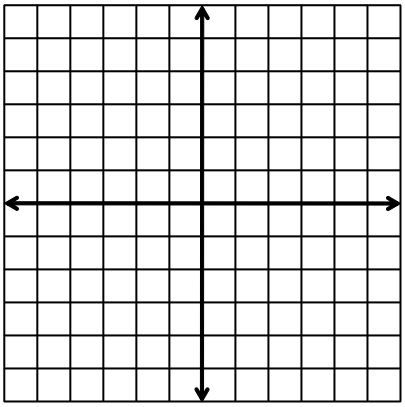

Graph $(x - 2)^2 + (y + 1)^2 = 4$.

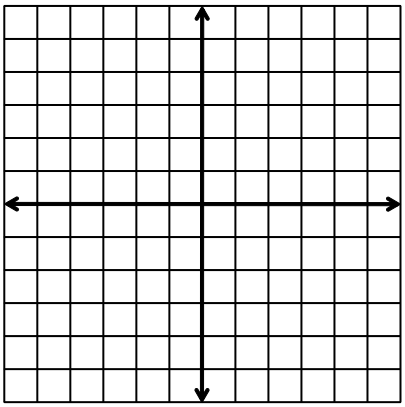

The point (1, 4) is on a circle centered at the origin. Prove or disprove that the point $(3, \sqrt{7})$ is on the circle.

Assignment: 559 #2, 4, 6, 8, 10, 12, 13, 14, 19, 20, 23, 24, 26, 28, 30, 34, 35, 36, 38, 41 = 20 total